vul de som in en reken het antwoord uit

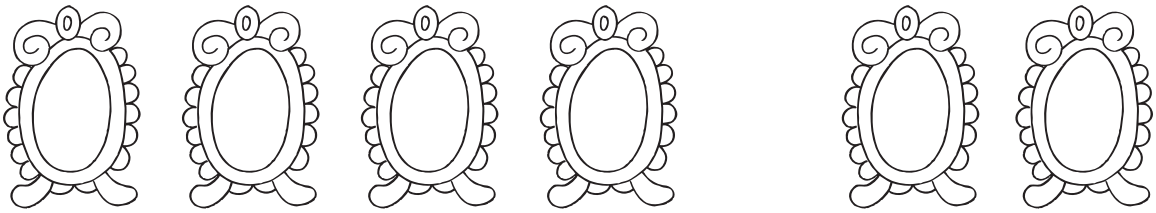

... - ... = ...

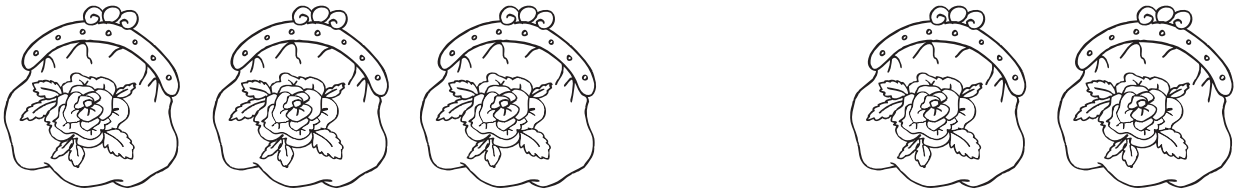

... - ... = ...

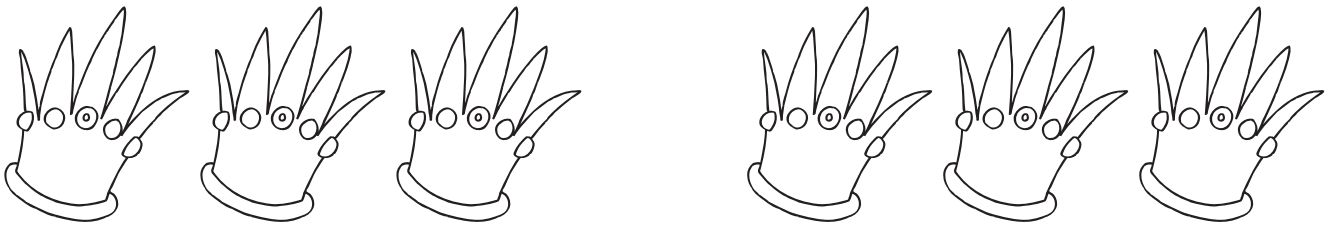

... - ... = ...

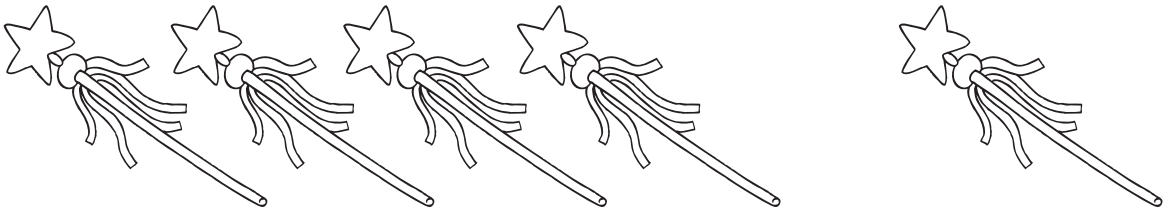

... - ... = ...

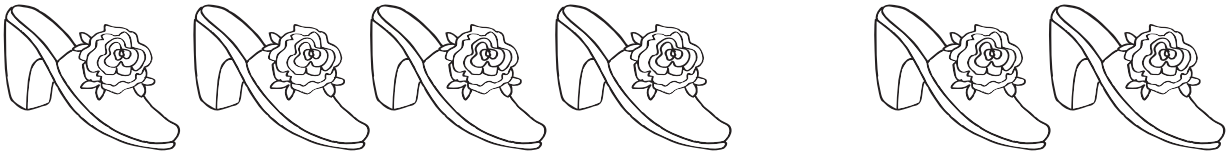

... - ... = ...

Chiggy.eu